Name _____ Class _____ Date _____

1-3 Homework

Linear Inequalities with Context

Solve the system of inequalities.

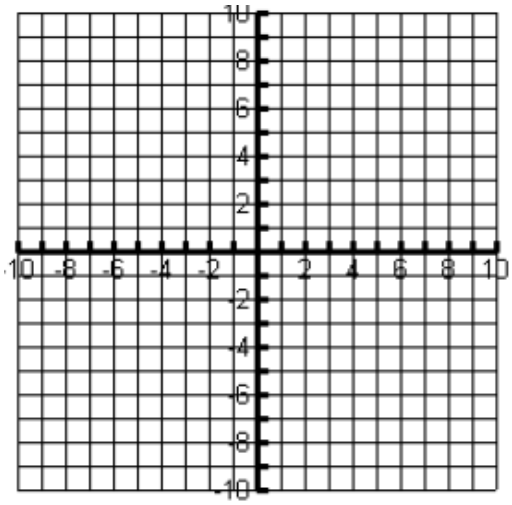

$2x+3y>-9$

$-x+y\le 4$

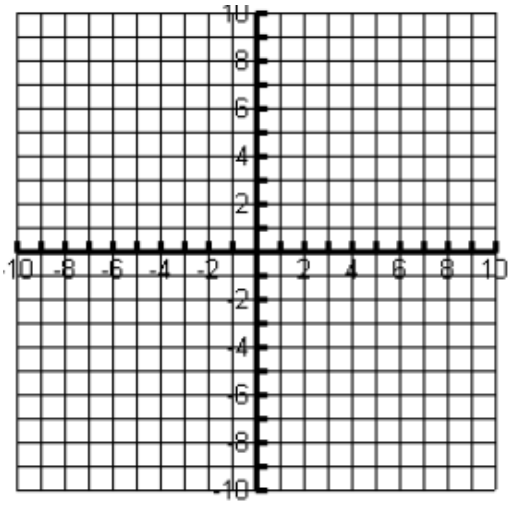

$4x+2y\le -8$

$-x-3y<6$

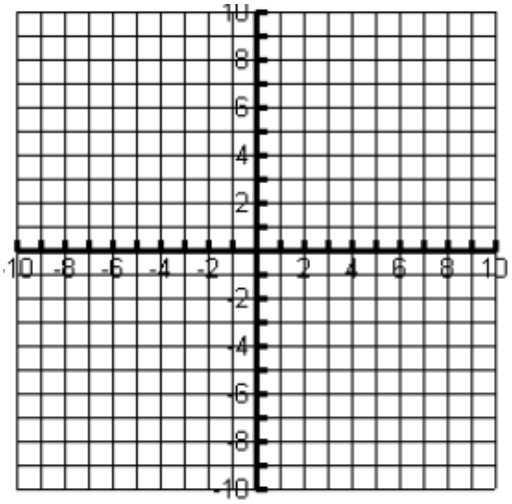

$f(x)>2x^2-6x-7$

$4x+f(x)\le 10$

$-(x-2)^2+7\le y$

$-2x+2y<-6$

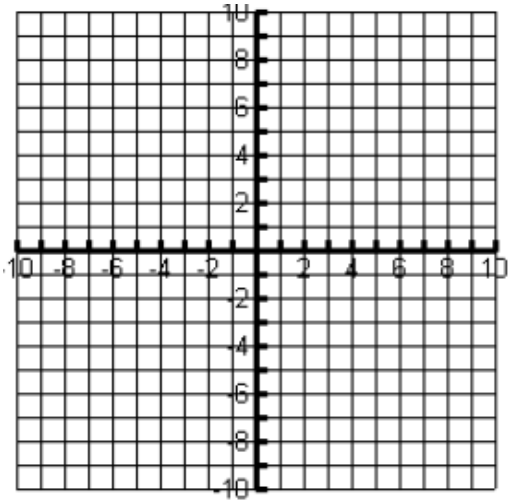

****Try to graph the quadratic function without a calculator.****

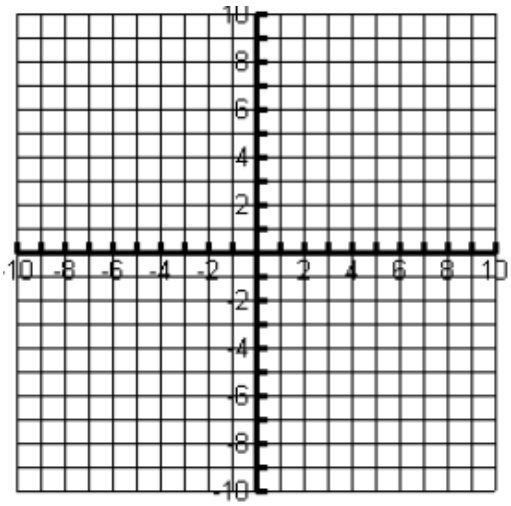

$y < -x + 4$

$y < x - 6$

$y > -3x - 4$

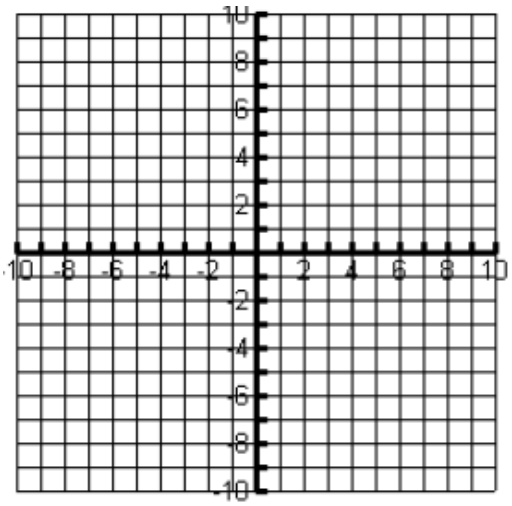

$f(x) \le -(x+3)^2 + 8$

$f(x) \ge 2(x+3)^2 - 6$

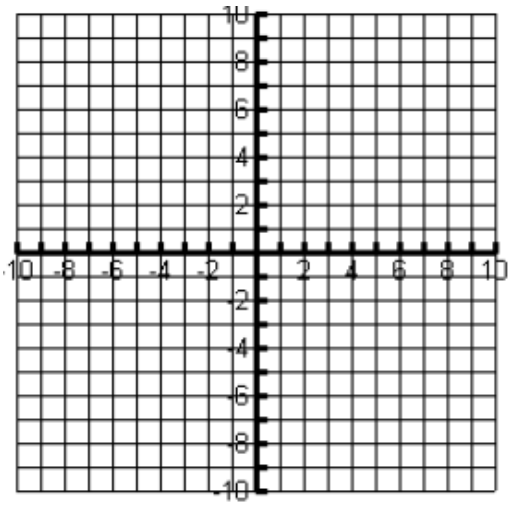

A sundae requires 3 ice-cream scoops and 4 strawberries, and a milkshake requires 2 ice-cream scoops and 6 strawberries. Ramses wants to make sundaes and milkshakes with at most 25 ice-cream scoops and 37 strawberries. Let's form a system of inequalities to represent his conditions. Let x denote the number of sundaes he makes and y the number of milkshakes he makes. Graph your solution on the following graph.

For a person of height h (in inches), a healthy weight W (in pounds) is one that satisfies this system of inequalities:

$$w \ge \frac{19h^2}{703}$$

$$w \le \frac{25h^2}{703}$$

Graph the system for 0 ≤ h ≤ 80 using your graphing calculator. What is the range of healthy weights for a person 67 inches tall?